Matching fractions to a picture

Grade 1 Fractions Worksheet

What fraction of each shape is colored? Circle the correct answer.

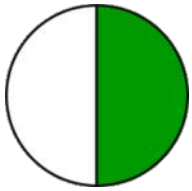

$\frac{1}{4}$ $\frac{1}{2}$ $\frac{4}{7}$ $\frac{1}{6}$

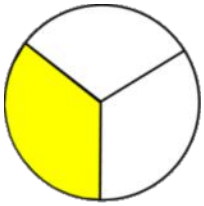

$\frac{1}{2}$ $\frac{1}{7}$ $\frac{1}{3}$ $\frac{1}{4}$

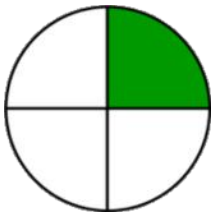

$\frac{1}{4}$ $\frac{2}{4}$ $\frac{3}{4}$ $\frac{4}{4}$

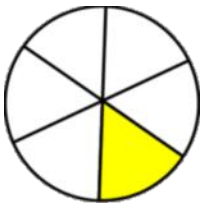

$\frac{1}{3}$ $\frac{2}{6}$ $\frac{2}{3}$ $\frac{1}{6}$

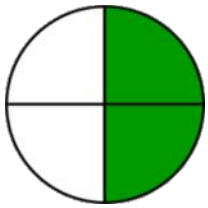

$\frac{2}{3}$ $\frac{2}{4}$ $\frac{1}{3}$ $\frac{1}{4}$

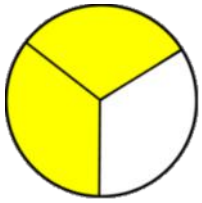

$\frac{3}{3}$ $\frac{1}{6}$ $\frac{1}{3}$ $\frac{2}{3}$

Matching fractions to a picture

Grade 1 Fractions Worksheet

What fraction of each shape is colored? Circle the correct answer.

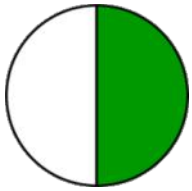

$\frac{1}{4}$ $\frac{1}{2}$ $\frac{4}{7}$ $\frac{1}{6}$

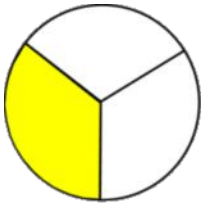

$\frac{1}{2}$ $\frac{1}{7}$ $\frac{1}{3}$ $\frac{1}{4}$

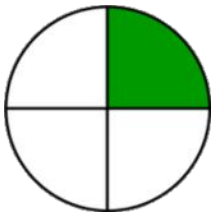

$\frac{1}{4}$ $\frac{2}{4}$ $\frac{3}{4}$ $\frac{4}{4}$

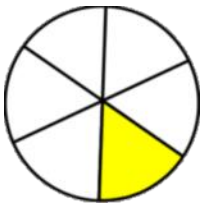

$\frac{1}{3}$ $\frac{2}{6}$ $\frac{2}{3}$ $\frac{1}{6}$

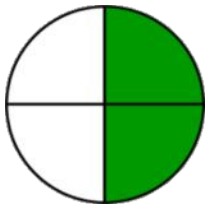

$\frac{2}{3}$ $\frac{2}{4}$ $\frac{1}{3}$ $\frac{1}{4}$

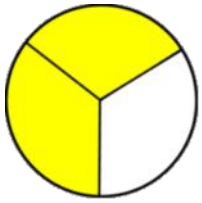

$\frac{3}{3}$ $\frac{1}{6}$ $\frac{1}{3}$ $\frac{2}{3}$